Naam: _____

Getalbegrip 4

Potlood

Eiland: Kennen van getallen
Doel: Schrijven van de getallen t/m 10

Opgave 1

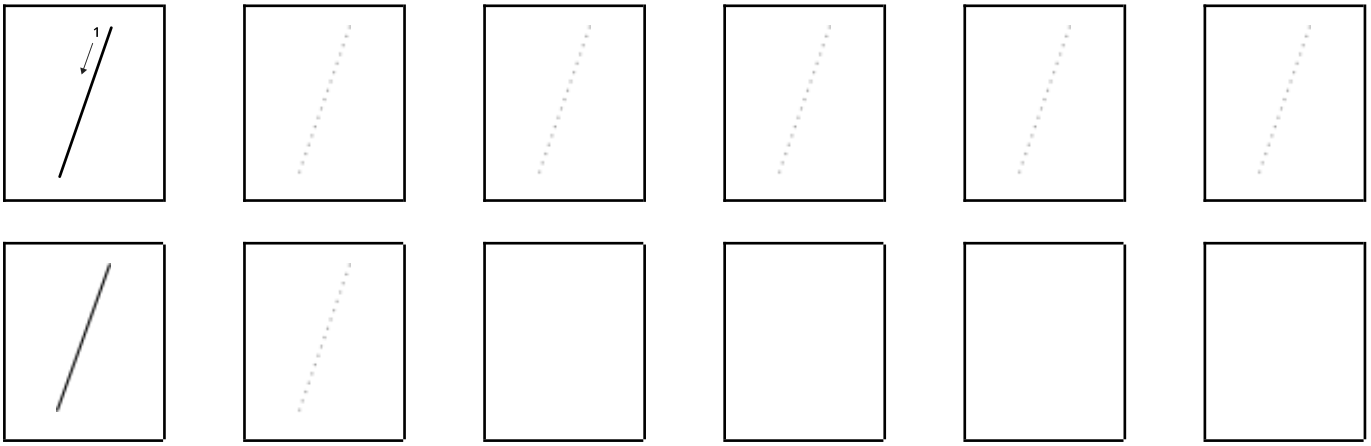

Schrijf het getal 1.

Opgave 2

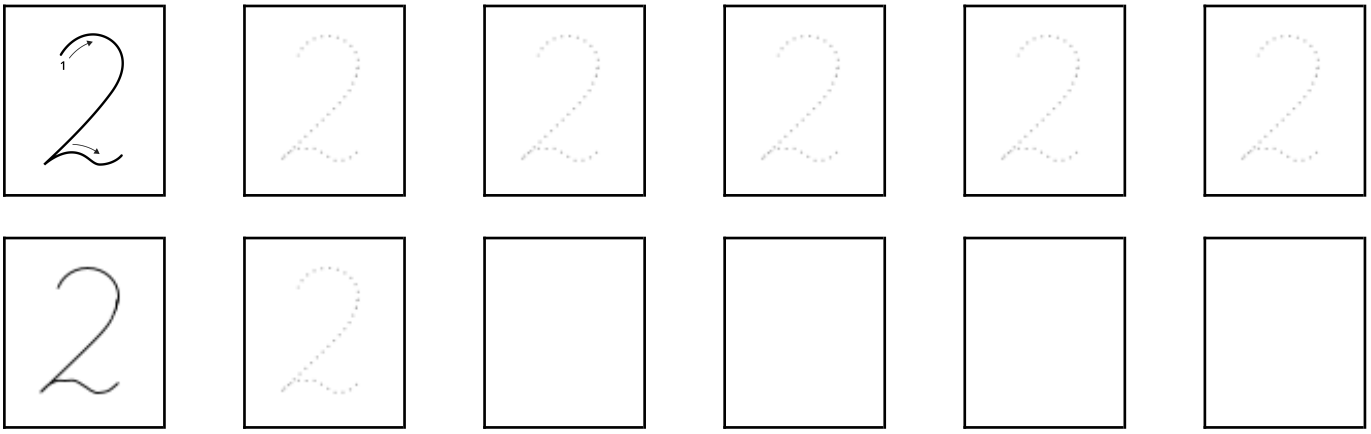

Schrijf het getal 2.

Opgave 3

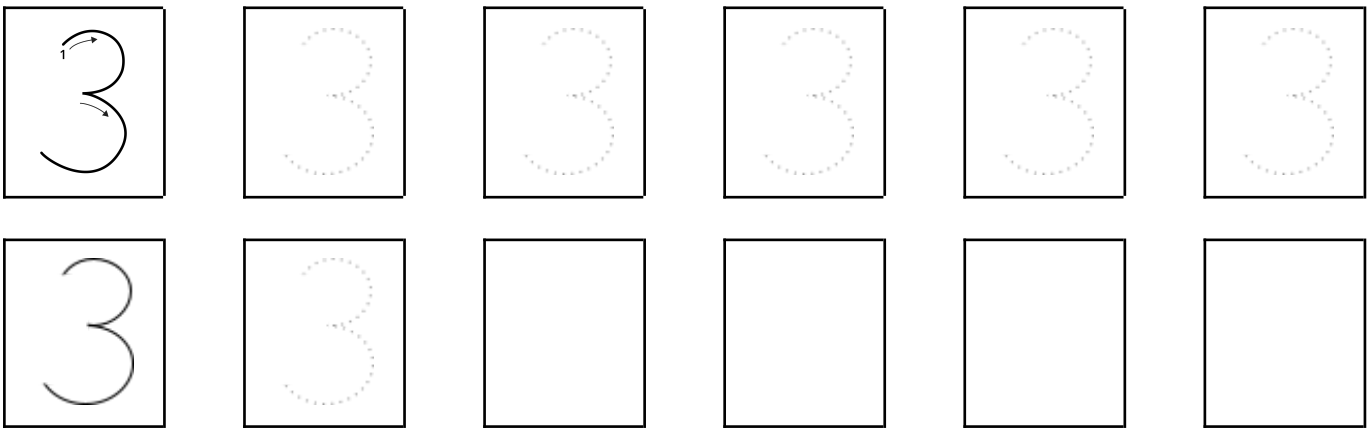

Schrijf het getal 3.

Naam: _____

Opgave 4

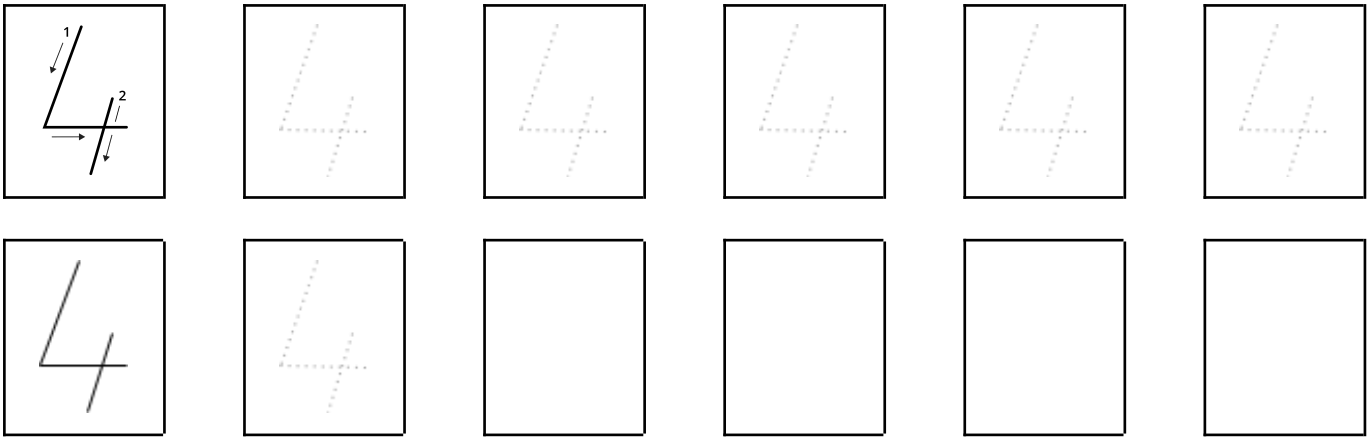

Schrijf het getal 4.

Opgave 5

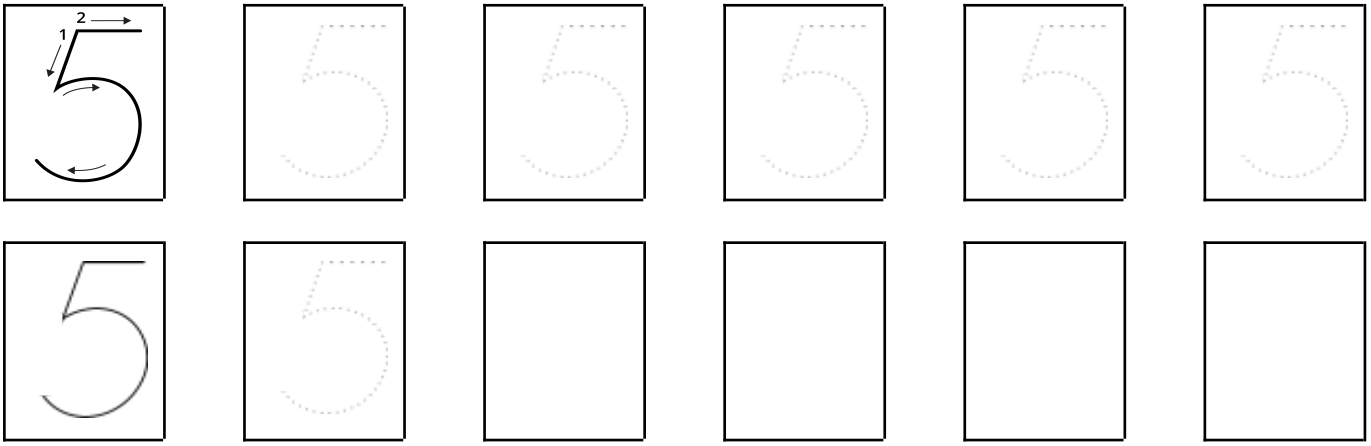

Schrijf het getal 5.

Opgave 6

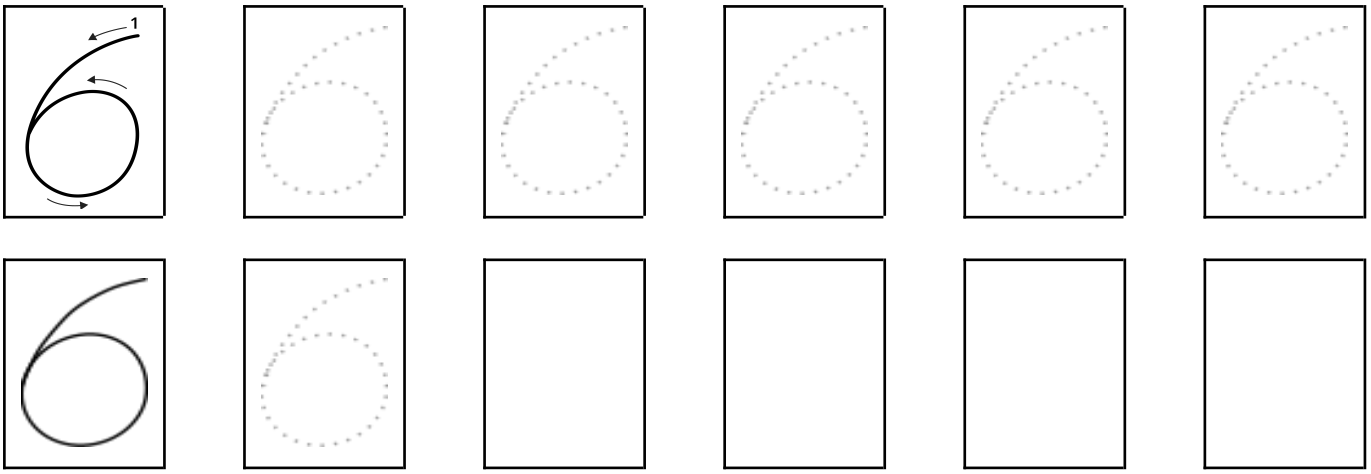

Schrijf het getal 6.

Naam: _____

Opgave 7

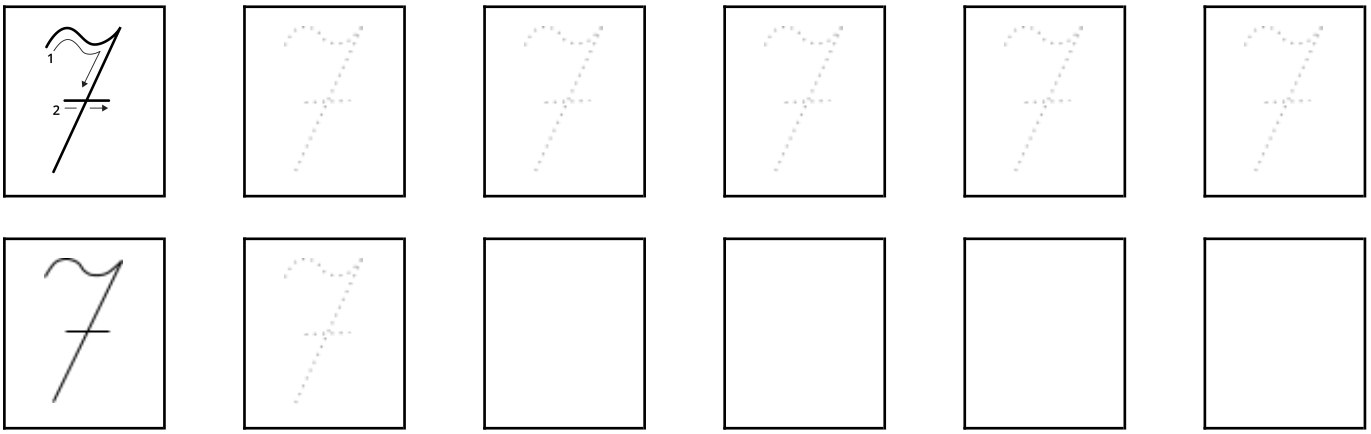

Schrijf het getal 7.

Opgave 8

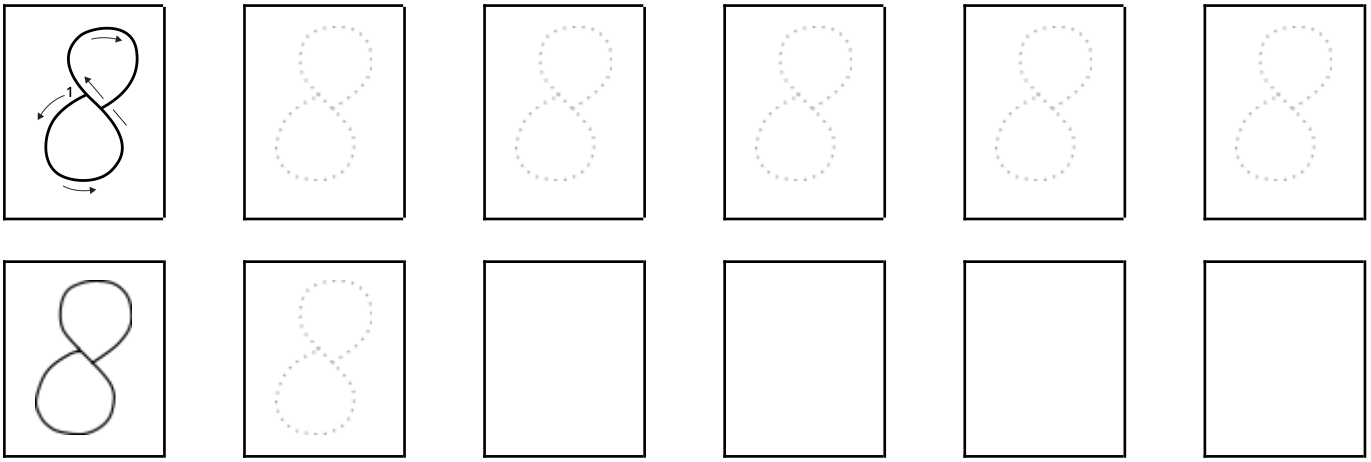

Schrijf het getal 8.

Opgave 9

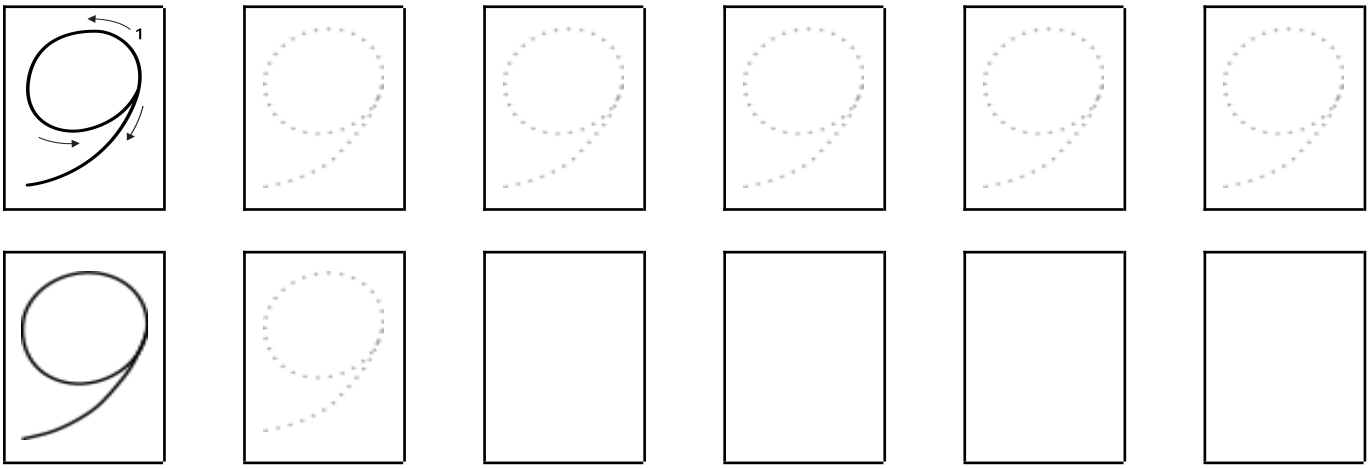

Schrijf het getal 9.

Naam: _____

Opgave 10

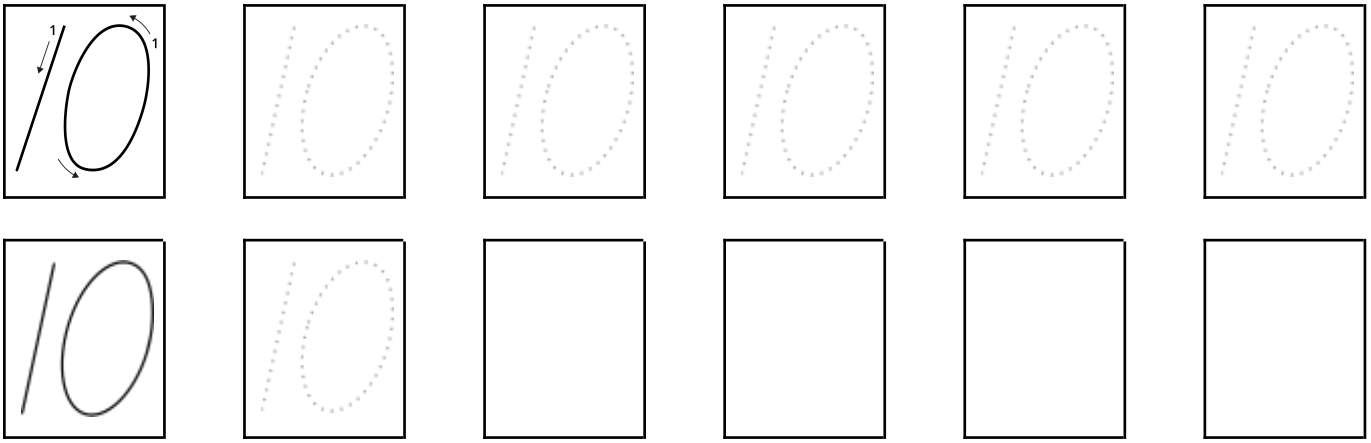

Schrijf het getal 10.