Naam: _____

Getalbegrip 9B

Potlood

Eiland: Tellen van hoeveelheden
Doel: Tellen van ongestructureerde hoeveelheden t/m 100

Opgave 1

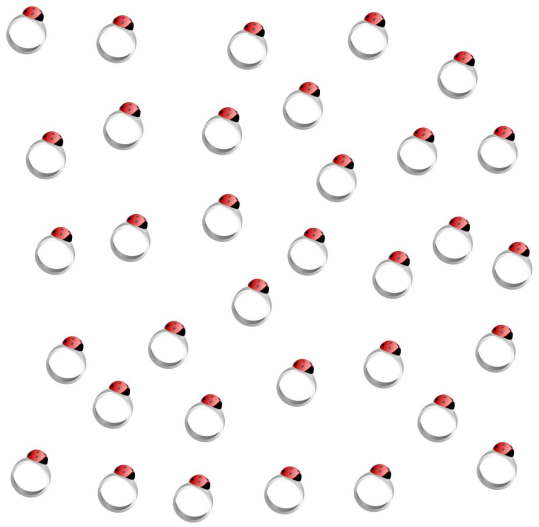

Hoeveel ringen tel je?

_____ ringen

Opgave 2

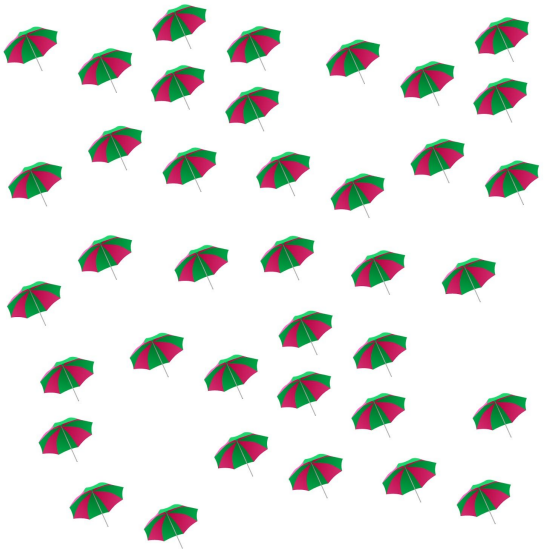

Hoeveel paraplu's tel je?

_____ paraplu's

Opgave 3

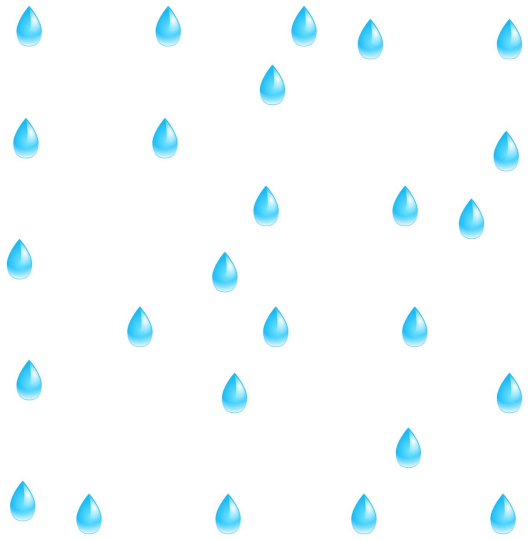

Hoeveel druppels tel je?

_____ druppels

Opgave 4

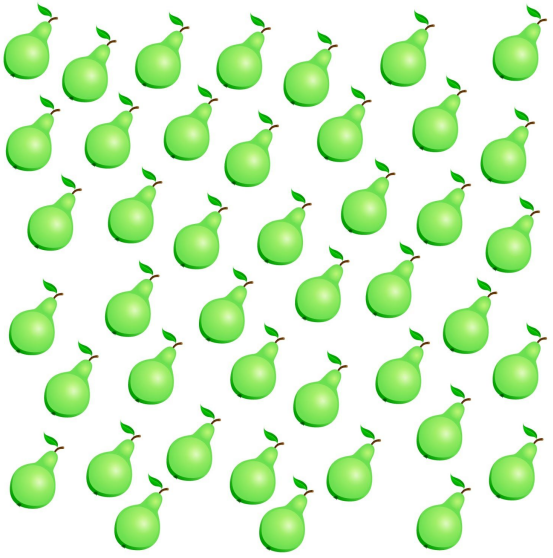

Hoeveel peren tel je?

_____ peren

Naam: _____

Opgave 5

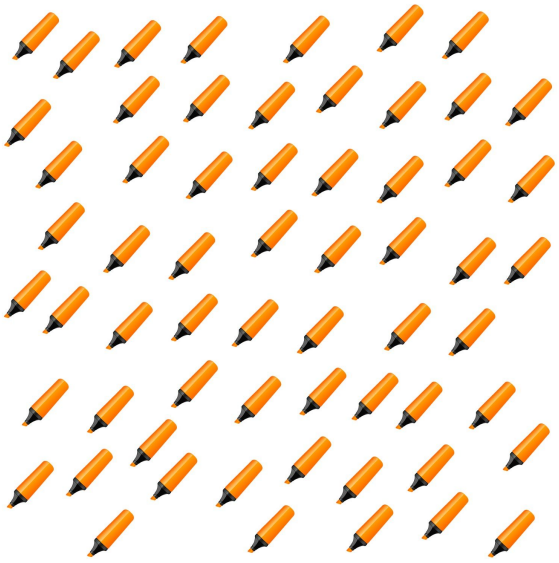

Hoeveel stiften tel je?

_____ stiften

Opgave 6

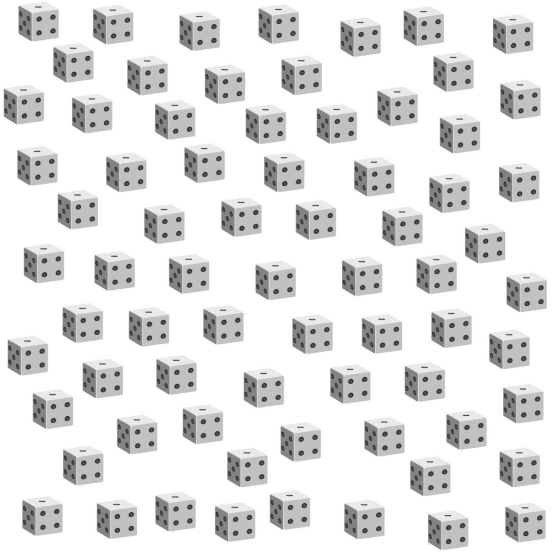

Hoeveel dobbelstenen tel je?

_____ dobbelstenen

Opgave 7

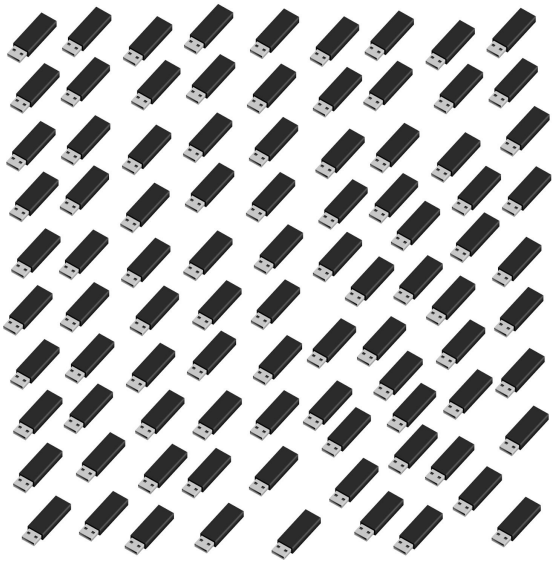

Hoeveel USB-sticks tel je?

_____ USB-sticks

Opgave 8

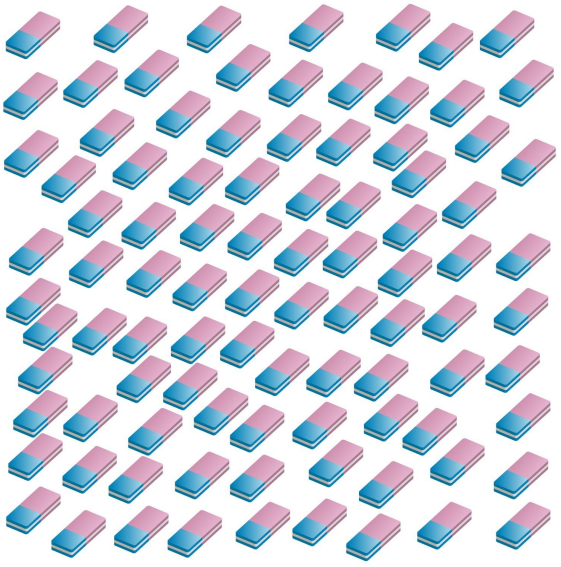

Hoeveel gummen tel je?

_____ gummen